
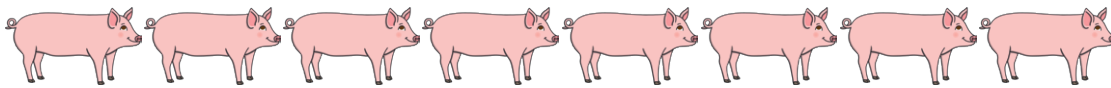





# Farm Counting

Count the number of animals in each row and write the answer in the circle.





# Farm Counting



Count the number of animals in each row and write the answer in the circle.



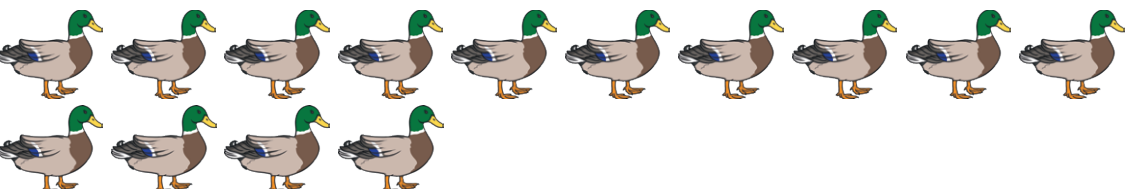

A row of 15 brown horses. The first row contains 10 horses and the second row contains 5 horses.





A row of 12 orange cats. The first row contains 10 cats and the second row contains 2 cats.





A row of 20 white sheep. The first row contains 10 sheep and the second row contains 10 sheep.



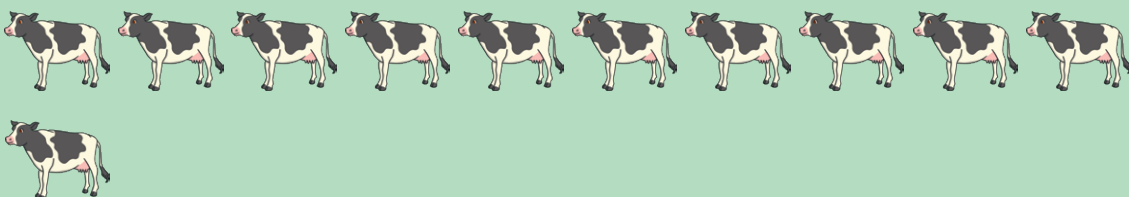

A row of 14 ducks. The first row contains 10 ducks and the second row contains 4 ducks.





A row of 17 pink pigs. The first row contains 10 pigs and the second row contains 7 pigs.



A row of 18 brown dogs. The first row contains 10 dogs and the second row contains 8 dogs.



A row of 11 black and white cows. The first row contains 10 cows and the second row contains 1 cow.



A row of 15 brown goats. The first row contains 10 goats and the second row contains 5 goats.

